Shape Properties – 2D

Name these shapes and write their properties.

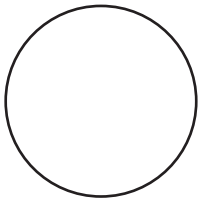	Name: _____ Number of sides: _____ Number of corners: _____	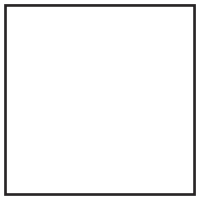	Name: _____ Number of sides: _____ Number of corners: _____
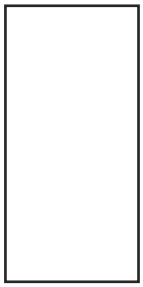	Name: _____ Number of sides: _____ Number of corners: _____	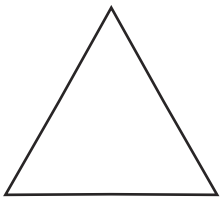	Name: _____ Number of sides: _____ Number of corners: _____
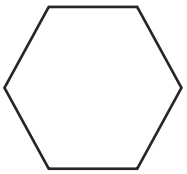	Name: _____ Number of sides: _____ Number of corners: _____	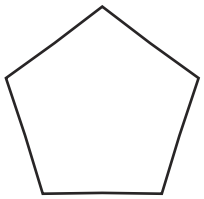	Name: _____ Number of sides: _____ Number of corners: _____
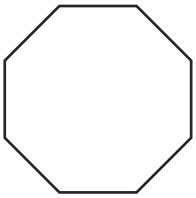	Name: _____ Number of sides: _____ Number of corners: _____	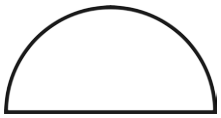	Name: _____ Number of sides: _____ Number of corners: _____

Challenge: Lucy says that all 2D shapes have the same number of sides as their number of corners. Is she right? Explain your answer.

_____

_____

_____

visit twinkl.com

Shape Symmetry

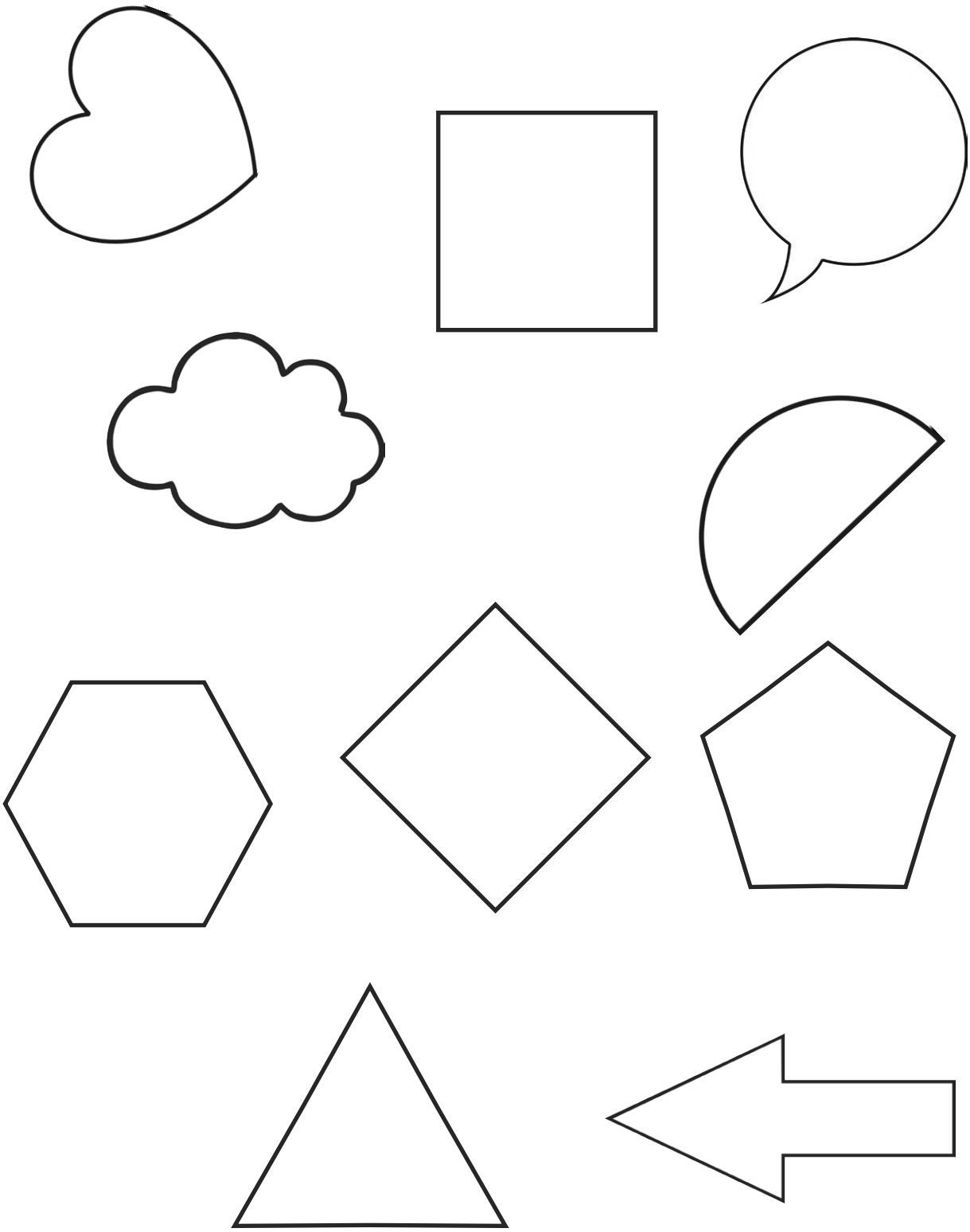

Some of these shapes have a vertical line of symmetry and some don't. Colour in the shapes that do have a vertical line of symmetry, and draw the line in the correct place.

visit twinkl.com

Quadrilateral Quiz

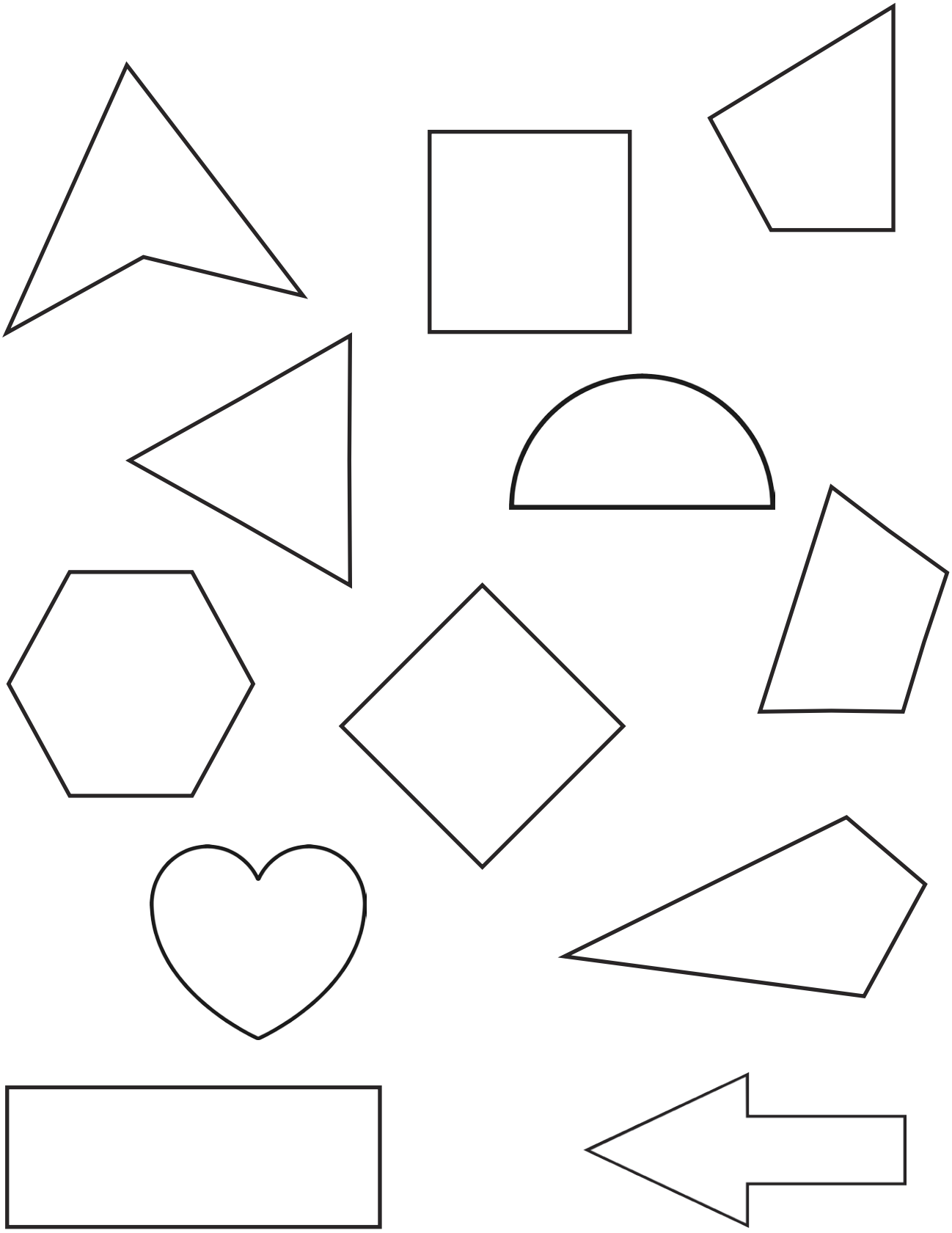

A quadrilateral is any shape with four sides and four corners. Colour in all the quadrilaterals.

visit twinkl.com

Shape Properties – 3D

Name these shapes and write their properties.

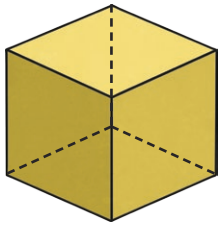	Name: _____ Number of faces: _____ Number of edges: _____ Number of vertices: _____	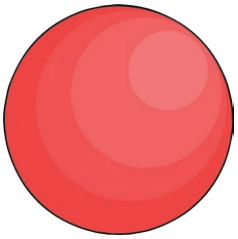	Name: _____ Number of faces: _____ Number of edges: _____ Number of vertices: _____
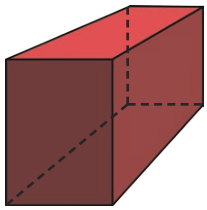	Name: _____ Number of faces: _____ Number of edges: _____ Number of vertices: _____	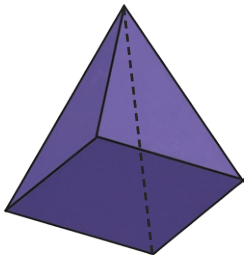	Name: _____ Number of faces: _____ Number of edges: _____ Number of vertices: _____
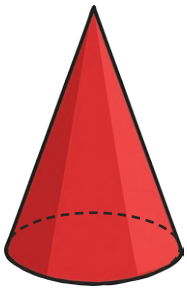	Name: _____ Flat faces: _____ Curved faces: _____ Number of edges: _____ Number of vertices: _____	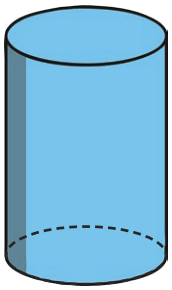	Name: _____ Flat faces: _____ Curved faces: _____ Number of edges: _____ Number of vertices: _____
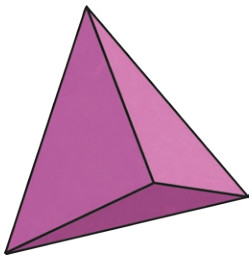	Name: _____ Number of faces: _____ Number of edges: _____ Number of vertices: _____	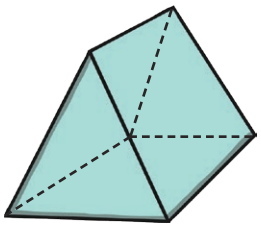	Name: _____ Number of faces: _____ Number of edges: _____ Number of vertices: _____

visit twinkl.com

What Shapes Can You See?

Look closely at some 3D shapes. Their faces are made up of 2D shapes. What shapes can you see? Match the 2D shape faces to the 3D shapes – some 2D shape faces may match with more than one 3D shape.

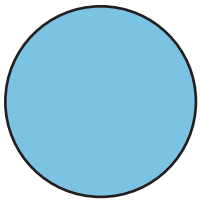

circle

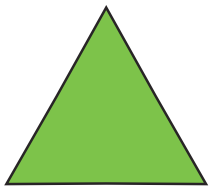

triangle

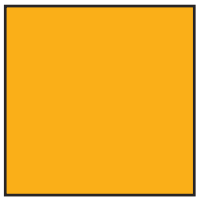

square

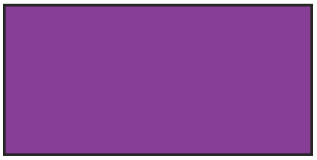

rectangle

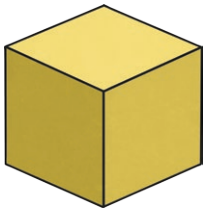

cube

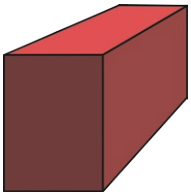

cuboid

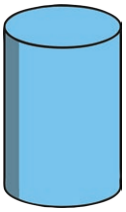

cylinder

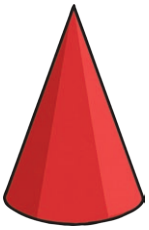

cone

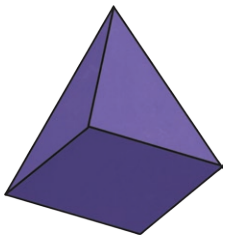

square-based pyramid

visit twinkl.com

Shape Sorting 1

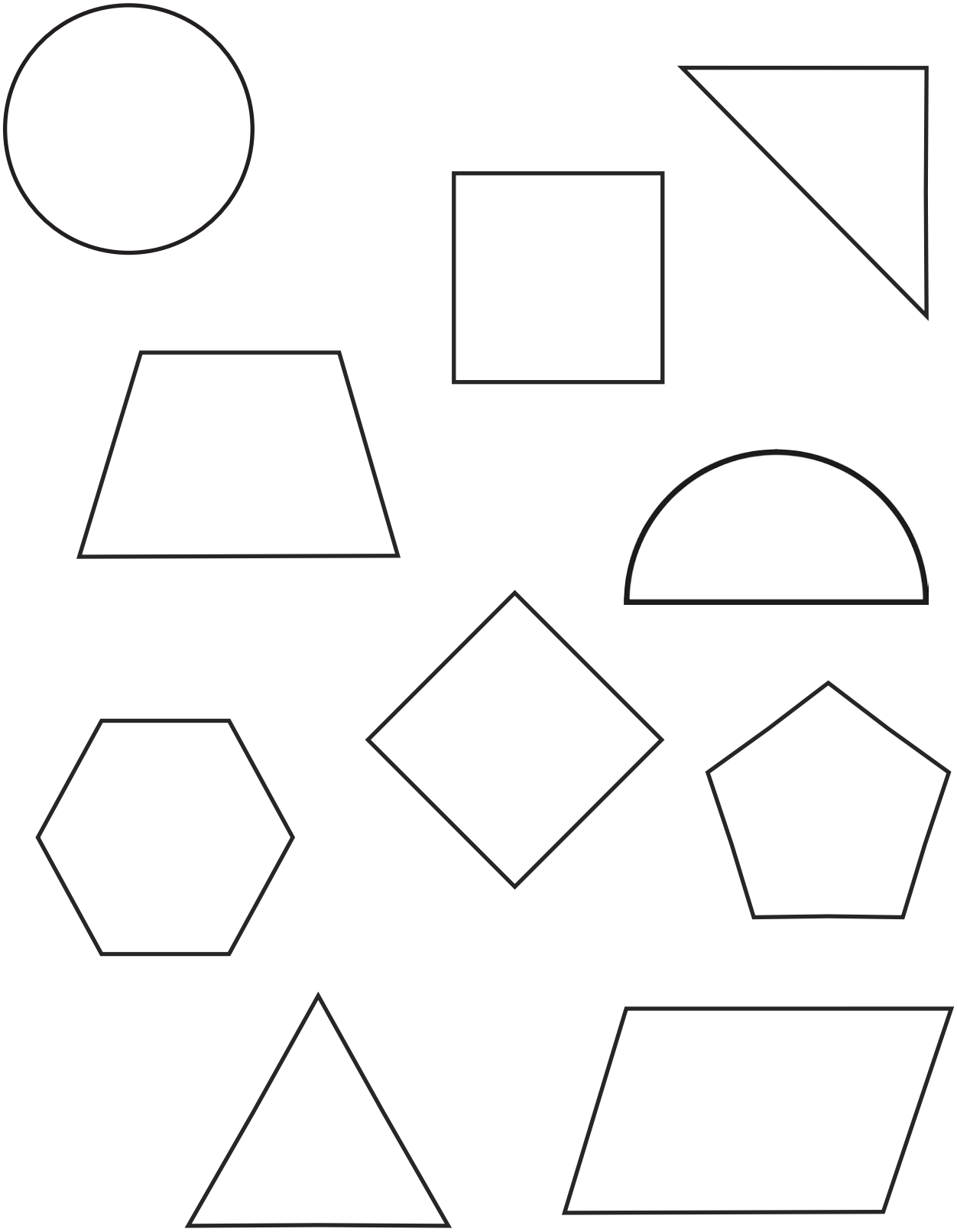

Cut out these shapes and stick them onto the correct part of the Carroll diagram.

visit twinkl.com

Carroll Diagram

Has three or fewer sides	Has more than three sides

Can you think of a different way to sort 2D shapes? Make your own Carroll diagram.

visit twinkl.com

Shape Sorting 2

Can you sort these 3D shapes into a Venn diagram? Think about which shape belongs in each circle. Do any belong in the middle? Do any belong outside the circles?

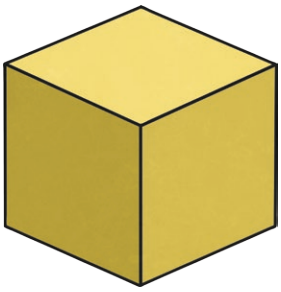 **cube**	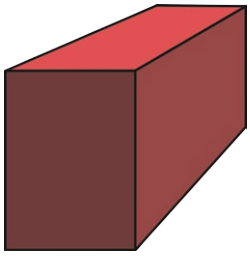 **cuboid**	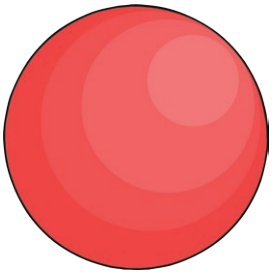 **sphere**
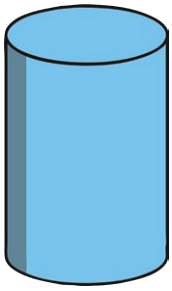 **cylinder**	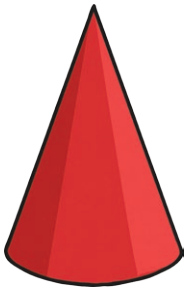 **cone**	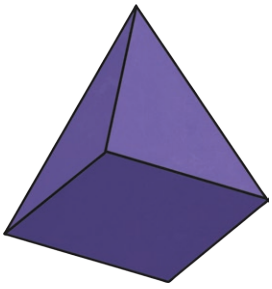 **square-based pyramid**

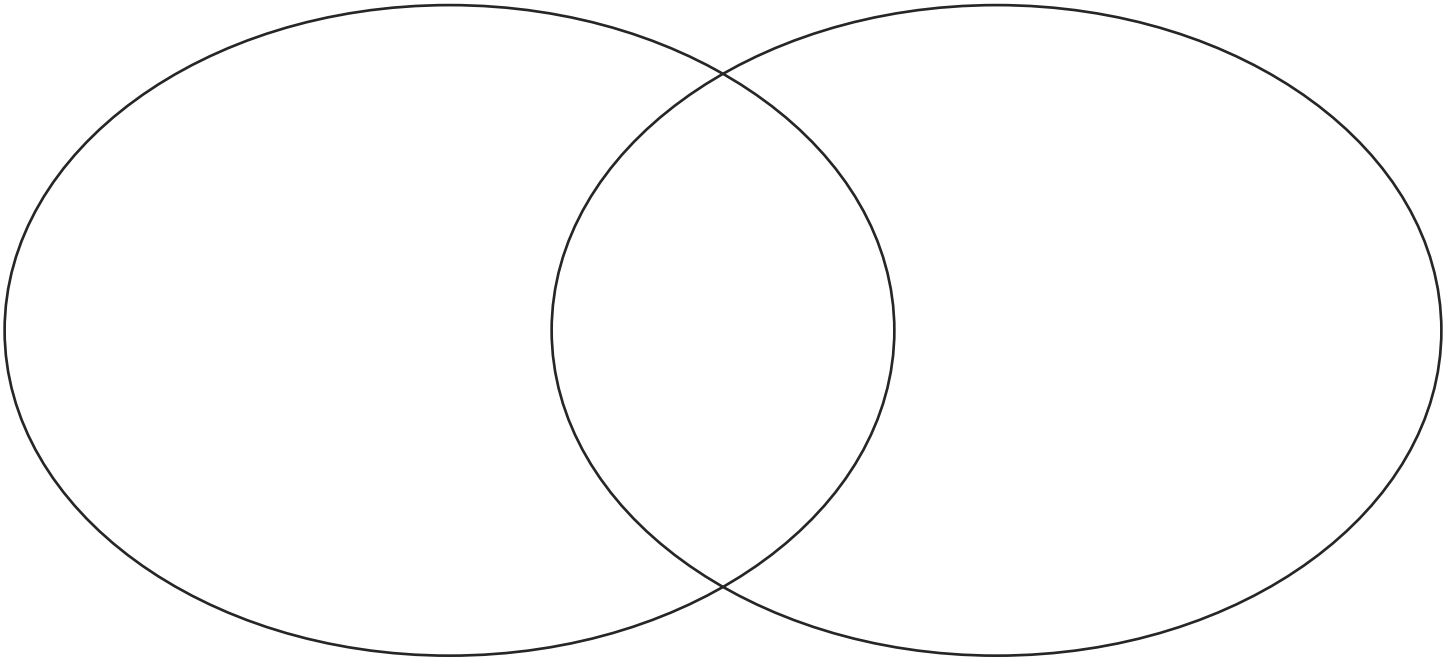

has a curved face **has a flat face**

visit twinkl.com